Question 2.1:

(i) Calculate the number of electrons which will together weigh one gram.

(ii) Calculate the mass and charge of one mole of electrons.

Answer

(i) Mass of one electron = 9.10939×10^{-31} kg

∴ Number of electrons that weigh 9.10939×10^{-31} kg = 1

Number of electrons that will weigh 1 g = (1×10^{-3} kg)

$$= \frac{1}{9.10939 \times 10^{-31}\ \text{kg}} \times \left(1 \times 10^{-3}\ \text{kg}\right)$$

$= 0.1098 \times 10^{-3+31}$

$= 0.1098 \times 10^{28}$

$= 1.098 \times 10^{27}$

(ii) Mass of one electron = 9.10939×10^{-31} kg

Mass of one mole of electron = $(6.022 \times 10^{23}) \times (9.10939 \times 10^{-31}$ kg)

$= 5.48 \times 10^{-7}$ kg

Charge on one electron = 1.6022×10^{-19} coulomb

Charge on one mole of electron = $(1.6022 \times 10^{-19}$ C) (6.022×10^{23})

$= 9.65 \times 10^{4}$ C

Question 2.2:

(i) Calculate the total number of electrons present in one mole of methane.

(ii) Find (a) the total number and (b) the total mass of neutrons in 7 mg of ^{14}C.

(Assume that mass of a neutron = 1.675×10^{-27} kg).

(iii) Find (a) the total number and (b) the total mass of protons in 34 mg of NH_3 at STP.

Will the answer change if the temperature and pressure are changed?

Answer

(i) Number of electrons present in 1 molecule of methane (CH_4)

{1(6) + 4(1)} = 10

Number of electrons present in 1 mole i.e., 6.023×10^{23} molecules of methane

$= 6.022 \times 10^{23} \times 10 = 6.022 \times 10^{24}$

(ii) (a) Number of atoms of ^{14}C in 1 mole= 6.023×10^{23}

Since 1 atom of ^{14}C contains (14 – 6) i.e., 8 neutrons, the number of neutrons in 14 g of ^{14}C is $(6.023 \times 10^{23}) \times 8$. Or, 14 g of ^{14}C contains $(6.022 \times 10^{23} \times 8)$ neutrons.

Website: www.vidhyarjan.com Email: contact@vidhyarjan.com Mobile: 9999 249717

Head Office: 1/3-H-A-2, Street # 6, East Azad Nagar, Delhi-110051
(One Km from 'Welcome' Metro Station)

Number of neutrons in 7 mg

$$= \frac{6.022 \times 10^{23} \times 8 \times 7 \text{ mg}}{1400 \text{ mg}}$$

$= 2.4092 \times 10^{21}$

(b) Mass of one neutron = 1.67493×10^{-27} kg

Mass of total neutrons in 7 g of ^{14}C

$= (2.4092 \times 10^{21})\ (1.67493 \times 10^{-27}$ kg)

$= 4.0352 \times 10^{-6}$ kg

(iii) (a) 1 mole of NH_3 = {1(14) + 3(1)} g of NH_3

= 17 g of NH_3

$= 6.022 \times 10^{23}$ molecules of NH_3

Total number of protons present in 1 molecule of NH_3

= {1(7) + 3(1)}

= 10

Number of protons in 6.023×10^{23} molecules of NH_3

$= (6.023 \times 10^{23})\ (10)$

$= 6.023 \times 10^{24}$

⇒ 17 g of NH_3 contains (6.023×10^{24}) protons.

Number of protons in 34 mg of NH^3

$$= \frac{6.022 \times 10^{24} \times 34 \text{ mg}}{17000 \text{ mg}}$$

$= 1.2046 \times 10^{22}$

(b) Mass of one proton = 1.67493×10^{-27} kg

Total mass of protons in 34 mg of NH_3

$= (1.67493 \times 10^{-27}$ kg$)\ (1.2046 \times 10^{22})$

$= 2.0176 \times 10^{-5}$ kg

The number of protons, electrons, and neutrons in an atom is independent of temperature and pressure conditions. Hence, the obtained values will remain unchanged if the temperature and pressure is changed.

Website: www.vidhyarjan.com *Email: contact@vidhyarjan.com* *Mobile: 9999 249717*

Head Office: 1/3-H-A-2, Street # 6, East Azad Nagar, Delhi-110051
(One Km from 'Welcome' Metro Station)

Question 2.3:

How many neutrons and protons are there in the following nuclei?

$^{13}_{6}C$, $^{16}_{8}O$, $^{24}_{12}Mg$, $^{56}_{26}Fe$, $^{88}_{38}Sr$

Answer

$^{13}_{6}C$:

Atomic mass = 13

Atomic number = Number of protons = 6

Number of neutrons = (Atomic mass) – (Atomic number)

= 13 – 6 = 7

$^{16}_{8}O$:

Atomic mass = 16

Atomic number = 8

Number of protons = 8

Number of neutrons = (Atomic mass) – (Atomic number)

= 16 – 8 = 8

$^{24}_{12}Mg$:

Atomic mass = 24

Atomic number = Number of protons = 12

Number of neutrons = (Atomic mass) – (Atomic number)

= 24 – 12 = 12

$^{56}_{26}Fe$:

Atomic mass = 56

Atomic number = Number of protons = 26

Number of neutrons = (Atomic mass) – (Atomic number)

= 56 – 26 = 30

$^{88}_{38}Sr$:

Atomic mass = 88

Atomic number = Number of protons = 38

Number of neutrons = (Atomic mass) – (Atomic number)

Website: www.vidhyarjan.com Email: contact@vidhyarjan.com Mobile: 9999 249717

Head Office: 1/3-H-A-2, Street # 6, East Azad Nagar, Delhi-110051
(One Km from 'Welcome' Metro Station)

= 88 – 38 = 50

Question 2.4:

Write the complete symbol for the atom with the given atomic number (Z) and Atomic mass (A)

(i) Z = 17, A = 35

(ii) Z = 92, A = 233

(iii) Z = 4, A = 9

Answer

(i) $^{35}_{17}Cl$ (ii) $^{233}_{92}U$ (iii) $^{9}_{4}Be$

Question 2.5:

Yellow light emitted from a sodium lamp has a wavelength (λ) of 580 nm. Calculate the frequency (v) and wave number ($\bar{v}$) of the yellow light.

Answer

From the expression,

$$\lambda = \frac{c}{v}$$

We get,

$$v = \frac{c}{\lambda} \text{ ..... (i)}$$

Where,

v = frequency of yellow light

c = velocity of light in vacuum = 3×10^8 m/s

λ = wavelength of yellow light = 580 nm = 580×10^{-9} m

Substituting the values in expression (i):

$$v = \frac{3\times10^8}{580\times10^{-9}} = 5.17\times10^{14}\ s^{-1}$$

Thus, frequency of yellow light emitted from the sodium lamp

= 5.17×10^{14} s^{-1}

Wave number of yellow light, $\bar{v} = \frac{1}{\lambda}$

Website: www.vidhyarjan.com Email: contact@vidhyarjan.com Mobile: 9999 249717

Head Office: 1/3-H-A-2, Street # 6, East Azad Nagar, Delhi-110051
(One Km from 'Welcome' Metro Station)

$$= \frac{1}{580 \times 10^{-9}} = 1.72 \times 10^{6}\ \text{m}^{-1}$$

Question 2.6:

Find energy of each of the photons which

(i) correspond to light of frequency 3×10^{15} Hz.

(ii) have wavelength of 0.50 Å.

Answer

(i) Energy (E) of a photon is given by the expression,

$E = h\nu$

Where,

h = Planck's constant = 6.626×10^{-34} Js

ν = frequency of light = 3×10^{15} Hz

Substituting the values in the given expression of E:

$E = (6.626 \times 10^{-34})\ (3 \times 10^{15})$

$E = 1.988 \times 10^{-18}$ J

(ii) Energy (E) of a photon having wavelength (λ) is given by the expression,

$$E = \frac{hc}{\lambda}$$

h = Planck's constant = 6.626×10^{-34} Js

c = velocity of light in vacuum = 3×10^{8} m/s

Substituting the values in the given expression of E:

$$E = \frac{(6.626 \times 10^{-34})(3 \times 10^{8})}{0.50 \times 10^{-10}} = 3.976 \times 10^{-15}\ \text{J}$$

$$\therefore E = 3.98 \times 10^{-15}\ \text{J}$$

Question 2.7:

Calculate the wavelength, frequency and wave number of a light wave whose period is 2.0×10^{-10} s.

Answer

Frequency (ν) of light $= \frac{1}{\text{Period}}$

Website: www.vidhyarjan.com Email: contact@vidhyarjan.com Mobile: 9999 249717

Head Office: 1/3-H-A-2, Street # 6, East Azad Nagar, Delhi-110051
(One Km from 'Welcome' Metro Station)

$$= \frac{1}{2.0\times10^{-10}\ \text{s}} = 5.0\times10^{9}\ \text{s}^{-1}$$

Wavelength (λ) of light $= \frac{c}{\nu}$

Where,

c = velocity of light in vacuum = 3×10^{8} m/s

Substituting the value in the given expression of λ:

$$\lambda = \frac{3\times10^{8}}{5.0\times10^{9}} = 6.0\times10^{-2}\ \text{m}$$

Wave number $(\bar{\nu})$ of light $= \frac{1}{\lambda} = \frac{1}{6.0\times10^{-2}} = 1.66\times10^{1}\ \text{m}^{-1} = 16.66\ \text{m}$

Question 2.8:

What is the number of photons of light with a wavelength of 4000 pm that provide 1 J of energy?

Answer

Energy (E) of a photon = hν

Energy (E_n) of 'n' photons = nhν

$$\Rightarrow n = \frac{E_n\lambda}{\text{hc}}$$

Where,

λ = wavelength of light = 4000 pm = 4000 $\times10^{-12}$ m

c = velocity of light in vacuum = 3 × 10^{8} m/s

h = Planck's constant = 6.626 × 10^{-34} Js

Substituting the values in the given expression of n:

$$n = \frac{(1)\times(4000\times10^{-12})}{(6.626\times10^{-34})(3\times10^{8})} = 2.012\times10^{16}$$

Hence, the number of photons with a wavelength of 4000 pm and energy of 1 J are 2.012 × 10^{16}.

Question 2.9:

Website: www.vidhyarjan.com Email: contact@vidhyarjan.com Mobile: 9999 249717

Head Office: 1/3-H-A-2, Street # 6, East Azad Nagar, Delhi-110051
(One Km from 'Welcome' Metro Station)

A photon of wavelength 4×10^{-7} m strikes on metal surface, the work function of the metal being 2.13 eV. Calculate (i) the energy of the photon (eV), (ii) the kinetic energy of the emission, and (iii) the velocity of the photoelectron (1 eV= 1.6020×10^{-19} J).

Answer

(i) Energy (E) of a photon = $h\nu = \frac{hc}{\lambda}$

Where,

h = Planck's constant = 6.626×10^{-34} Js

c = velocity of light in vacuum = 3×10^{8} m/s

λ = wavelength of photon = 4×10^{-7} m

Substituting the values in the given expression of *E:*

$$E = \frac{(6.626\times10^{-34})(3\times10^{8})}{4\times10^{-7}} = 4.9695\times10^{-19}\ \text{J}$$

Hence, the energy of the photon is 4.97×10^{-19} J.

(ii) The kinetic energy of emission E_k is given by

$$= h\nu - h\nu_0$$

$$= (E - W)\text{eV}$$

$$= \left(\frac{4.9695\times10^{-19}}{1.6020\times10^{-19}}\right)\text{eV} - 2.13\ \text{eV}$$

= (3.1020 – 2.13) eV

= 0.9720 eV

Hence, the kinetic energy of emission is 0.97 eV.

(iii) The velocity of a photoelectron (*v*) can be calculated by the expression,

$$\frac{1}{2}mv^2 = h\nu - h\nu_0$$

$$\Rightarrow v = \sqrt{\frac{2(h\nu - h\nu_0)}{m}}$$

Where, $(h\nu - h\nu_0)$ is the kinetic energy of emission in Joules and '*m*' is the mass of the photoelectron. Substituting the values in the given expression of *v*:

$$v = \sqrt{\frac{2\times(0.9720\times1.6020\times10^{-19})\text{J}}{9.10939\times10^{-31}\ \text{kg}}}$$

Website: www.vidhyarjan.com Email: contact@vidhyarjan.com Mobile: 9999 249717

Head Office: 1/3-H-A-2, Street # 6, East Azad Nagar, Delhi-110051
(One Km from 'Welcome' Metro Station)

$= \sqrt{0.3418 \times 10^{12}\ m^2 s^{-2}}$

$v = 5.84 \times 10^5\ ms^{-1}$

Hence, the velocity of the photoelectron is $5.84 \times 10^5\ ms^{-1}$.

Question 2.10:

Electromagnetic radiation of wavelength 242 nm is just sufficient to ionise the sodium atom. Calculate the ionisation energy of sodium in kJ mol^{-1}.

Answer

Energy of sodium (E) $= \frac{N_A hc}{\lambda}$

$$= \frac{(6.023 \times 10^{23}\ mol^{-1})(6.626 \times 10^{-34}\ Js)(3 \times 10^8\ ms^{-1})}{242 \times 10^{-9}\ m}$$

$= 4.947 \times 10^5\ J\ mol^{-1}$

$= 494.7 \times 10^3\ J\ mol^{-1}$

$= 494\ kJ\ mol^{-1}$

Question 2.11:

A 25 watt bulb emits monochromatic yellow light of wavelength of 0.57μm. Calculate the rate of emission of quanta per second.

Answer

Power of bulb, P = 25 Watt = 25 Js^{-1}

Energy of one photon, $E = h\nu = \frac{hc}{\lambda}$

Substituting the values in the given expression of E:

$$E = \frac{(6.626 \times 10^{-34})(3 \times 10^8)}{(0.57 \times 10^{-6})} = 34.87 \times 10^{-20}\ J$$

$E = 34.87 \times 10^{-20}$ J

Rate of emission of quanta per second

$$= \frac{25}{34.87 \times 10^{-20}} = 7.169 \times 10^{19}\ s^{-1}$$

Website: www.vidhyarjan.com Email: contact@vidhyarjan.com Mobile: 9999 249717

Head Office: 1/3-H-A-2, Street # 6, East Azad Nagar, Delhi-110051
(One Km from 'Welcome' Metro Station)

Question 2.12:

Electrons are emitted with zero velocity from a metal surface when it is exposed to radiation of wavelength 6800 Å. Calculate threshold frequency (ν_0) and work function (W_0) of the metal.

Answer

Threshold wavelength of radian $(\lambda_0) = 6800\text{Å}$ = 6800 × 10^{-10} m

Threshold frequency (ν_0) of the metal

$$= \frac{c}{\lambda_0} = \frac{3\times10^8\ \text{ms}^{-1}}{6.8\times10^{-7}\text{m}} = 4.41 \times 10^{14}\ \text{s}^{-1}$$

Thus, the threshold frequency (ν_0) of the metal is 4.41 × 10^{14} s^{-1}.

Hence, work function (W_0) of the metal = hν_0

= (6.626 × 10^{-34} Js) (4.41 × 10^{14} s^{-1})

= 2.922 × 10^{-19} J

Question 2.13:

What is the wavelength of light emitted when the electron in a hydrogen atom undergoes transition from an energy level with n = 4 to an energy level with n = 2?

Answer

The n_i = 4 to n_f = 2 transition will give rise to a spectral line of the Balmer series. The energy involved in the transition is given by the relation,

$$E = 2.18\times10^{-18}\left[\frac{1}{n_i^2} - \frac{1}{n_f^2}\right]$$

Substituting the values in the given expression of *E:*

$$E = 2.18\times10^{-18}\left[\frac{1}{4^2} - \frac{1}{2^2}\right]$$

$$= 2.18\times10^{-18}\left[\frac{1-4}{16}\right]$$

$$= 2.18\times10^{-18}\times\left(-\frac{3}{16}\right)$$

E = – (4.0875 × 10^{-19} J)

Website: www.vidhyarjan.com Email: contact@vidhyarjan.com Mobile: 9999 249717

Head Office: 1/3-H-A-2, Street # 6, East Azad Nagar, Delhi-110051
(One Km from 'Welcome' Metro Station)

The negative sign indicates the energy of emission.

Wavelength of light emitted $(\lambda) = \frac{hc}{E}$

$\left(\text{since } E = \frac{hc}{\lambda}\right)$

Substituting the values in the given expression of λ:

$$\lambda = \frac{(6.626 \times 10^{-34})(3 \times 10^{8})}{4.0875 \times 10^{-19}}$$

$$\lambda = 4.8631 \times 10^{-7} \text{ m}$$

$$= 486.3 \times 10^{-9} \text{ m}$$

$$= 486 \text{ nm}$$

Question 2.14:

How much energy is required to ionise a H atom if the electron occupies n = 5 orbit? Compare your answer with the ionization enthalpy of H atom (energy required to remove the electron from n =1 orbit).

Answer

The expression of energy is given by,

$$E_n = \frac{-(2.18 \times 10^{-18}) Z^2}{n^2}$$

Where,

Z = atomic number of the atom

n = principal quantum number

For ionization from n_1 = 5 to $n_2 = \infty$,

Website: www.vidhyarjan.com Email: contact@vidhyarjan.com Mobile: 9999 249717

Head Office: 1/3-H-A-2, Street # 6, East Azad Nagar, Delhi-110051
(One Km from 'Welcome' Metro Station)

$$\Delta E = E_{\infty} - E_5$$

$$= \left[\left\{\frac{-(2.18\times10^{-18}\ \text{J})(1)^2}{(\infty)^2}\right\} - \left\{\frac{-(2.18\times10^{-18}\ \text{J})(1)^2}{(5)^2}\right\}\right]$$

$$= (2.18\times10^{-18}\ \text{J})\left(\frac{1}{(5)^2}\right) \qquad \left(\text{Since } \frac{1}{\infty} = 0\right)$$

$$= 0.0872\times10^{-18}\ \text{J}$$

$$\Delta E = 8.72\times10^{-20}\ \text{J}$$

Hence, the energy required for ionization from n = 5 to n = ∞ is 8.72 × 10^{-20} J.

Energy required for n_1 = 1 to n = ∞,

$$\Delta E' = E_{\infty} - E_1$$

$$= \left[\left\{\frac{-(2.18\times10^{-18})(1)^2}{(\infty)^2}\right\} - \left\{\frac{-(2.18\times10^{-18})(1)^2}{(1)^2}\right\}\right]$$

$$= (2.18\times10^{-18})[1-0]$$

$$= 2.18\times10^{-18}\ \text{J}$$

Hence, less energy is required to ionize an electron in the 5th orbital of hydrogen atom as compared to that in the ground state.

Question 2.15:

What is the maximum number of emission lines when the excited electron of an H atom in n = 6 drops to the ground state?

Answer

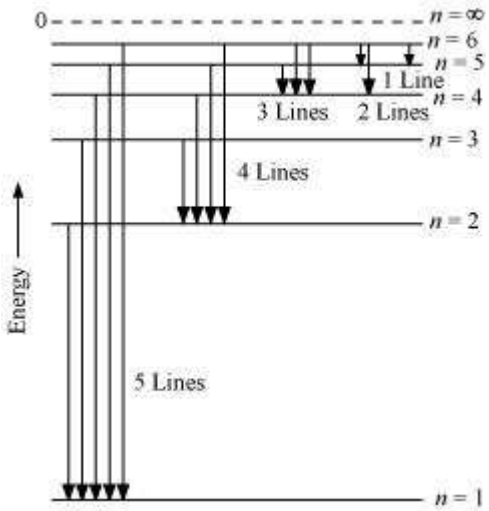

When the excited electron of an H atom in n = 6 drops to the ground state, the following transitions are possible:

Website: www.vidhyarjan.com Email: contact@vidhyarjan.com Mobile: 9999 249717

Head Office: 1/3-H-A-2, Street # 6, East Azad Nagar, Delhi-110051
(One Km from 'Welcome' Metro Station)

Hence, a total number of (5 + 4 + 3 + 2 + 1) 15 lines will be obtained in the emission spectrum.

The number of spectral lines produced when an electron in the nth level drops down to the ground state is given by $\frac{n(n-1)}{2}$.

Given,

$n = 6$

Number of spectral lines $= \frac{6(6-1)}{2} = 15$

Question 2.16:

(i) The energy associated with the first orbit in the hydrogen atom is -2.18×10^{-18} J atom^{-1}. What is the energy associated with the fifth orbit?

(ii) Calculate the radius of Bohr's fifth orbit for hydrogen atom.

Answer

(i) Energy associated with the fifth orbit of hydrogen atom is calculated as:

$$E_5 = \frac{-(2.18\times10^{-18})}{(5)^2} = \frac{-2.18\times10^{-18}}{25}$$

$E_5 = -8.72 \times 10^{-20}$ J

(ii) Radius of Bohr's n^{th} orbit for hydrogen atom is given by,

$r_n = (0.0529 \text{ nm})\, n^2$

Website: www.vidhyarjan.com Email: contact@vidhyarjan.com Mobile: 9999 249717

Head Office: 1/3-H-A-2, Street # 6, East Azad Nagar, Delhi-110051
(One Km from 'Welcome' Metro Station)

For,

n = 5

r_5 = (0.0529 nm) $(5)^2$

r_5 = 1.3225 nm

Question 2.17:

Calculate the wave number for the longest wavelength transition in the Balmer series of atomic hydrogen.

Answer

For the Balmer series, n_i = 2. Thus, the expression of wavenumber $(\bar{\nu})$ is given by,

$$\bar{\nu} = \left[\frac{1}{(2)^2} - \frac{1}{n_f^2}\right]\left(1.097 \times 10^7 \text{ m}^{-1}\right)$$

Wave number $(\bar{\nu})$ is inversely proportional to wavelength of transition. Hence, for the longest wavelength transition, $\bar{\nu}$ has to be the smallest.

For $\bar{\nu}$ to be minimum, n_f should be minimum. For the Balmer series, a transition from n_i = 2 to n_f = 3 is allowed. Hence, taking n_f = 3, we get:

$$\bar{\nu} = \left(1.097 \times 10^7\right)\left[\frac{1}{2^2} - \frac{1}{3^2}\right]$$

$$\bar{\nu} = \left(1.097 \times 10^7\right)\left[\frac{1}{4} - \frac{1}{9}\right]$$

$$= \left(1.097 \times 10^7\right)\left(\frac{9-4}{36}\right)$$

$$= \left(1.097 \times 10^7\right)\left(\frac{5}{36}\right)$$

$\bar{\nu}$ = 1.5236 × 10^6 m^{-1}

Question 2.18:

What is the energy in joules, required to shift the electron of the hydrogen atom from the first Bohr orbit to the fifth Bohr orbit and what is the wavelength of the light emitted when the electron returns to the ground state? The ground state electron energy is – 2.18 × 10^{-11} ergs.

Website: www.vidhyarjan.com Email: contact@vidhyarjan.com Mobile: 9999 249717

Head Office: 1/3-H-A-2, Street # 6, East Azad Nagar, Delhi-110051
(One Km from 'Welcome' Metro Station)

Answer

Energy (E) of the nth Bohr orbit of an atom is given by,

$$E_n = \frac{-\left(2.18\times10^{-18}\right)Z^2}{n^2}$$

Where,

Z = atomic number of the atom

Ground state energy = – 2.18 × 10^{-11} ergs

= –2.18 × 10^{-11} × 10^{-7} J

= – 2.18 × 10^{-18} J

Energy required to shift the electron from n = 1 to n = 5 is given as:

$\Delta E = E_5 - E_1$

$$= \frac{-\left(2.18\times10^{-18}\right)(1)^2}{(5)^2} - \left(-2.18\times10^{-18}\right)$$

$$= \left(2.18\times10^{-18}\right)\left[1-\frac{1}{25}\right]$$

$$= \left(2.18\times10^{-18}\right)\left(\frac{24}{25}\right) = 2.0928\times10^{-18}\ \text{J}$$

$$\text{Wavelength of emitted light} = \frac{hc}{E}$$

$$= \frac{\left(6.626\times10^{-34}\right)\left(3\times10^{8}\right)}{\left(2.0928\times10^{-18}\right)}$$

$$= 9.498\times10^{-8}\ \text{m}$$

Question 2.19:

The electron energy in hydrogen atom is given by E_n = (–2.18 × 10^{-18})/n^2 J. Calculate the energy required to remove an electron completely from the n = 2 orbit. What is the longest wavelength of light in cm that can be used to cause this transition?

Answer

Given,

$$E_n = -\frac{2.18\times10^{-18}}{n^2}\text{J}$$

Website: www.vidhyarjan.com Email: contact@vidhyarjan.com Mobile: 9999 249717

Head Office: 1/3-H-A-2, Street # 6, East Azad Nagar, Delhi-110051
(One Km from 'Welcome' Metro Station)

Energy required for ionization from n = 2 is given by,

$$\Delta E = E_{\infty} - E_2$$

$$= \left[\left(\frac{-2.18\times10^{-18}}{(\infty)^2}\right) - \left(\frac{-2.18\times10^{-18}}{(2)^2}\right)\right] \text{J}$$

$$= \left[\frac{2.18\times10^{-18}}{4} - 0\right] \text{J}$$

$= 0.545 \times 10^{-18}$ J

$\Delta E = 5.45 \times 10^{-19}$ J

$$\lambda = \frac{hc}{\Delta E}$$

Here, λ is the longest wavelength causing the transition.

$$\lambda = \frac{(6.626\times10^{-34})(3\times10^{8})}{5.45\times10^{-19}} = 3.647\times10^{-7}\,\text{m}$$

$= 3647 \times 10^{-10}$ m

= 3647 Å

Question 2.20:

Calculate the wavelength of an electron moving with a velocity of 2.05×10^{7} ms^{-1}.

Answer

According to de Broglie's equation,

$$\lambda = \frac{h}{mv}$$

Where,

λ = wavelength of moving particle

m = mass of particle

v = velocity of particle

h = Planck's constant

Substituting the values in the expression of λ:

Website: www.vidhyarjan.com Email: contact@vidhyarjan.com Mobile: 9999 249717

Head Office: 1/3-H-A-2, Street # 6, East Azad Nagar, Delhi-110051
(One Km from 'Welcome' Metro Station)

$$\lambda = \frac{6.626\times10^{-34}\ \text{Js}}{(9.10939\times10^{-31}\ \text{kg})(2.05\times10^{7}\ \text{ms}^{-1})}$$

$$\lambda = 3.548\times10^{-11}\ \text{m}$$

Hence, the wavelength of the electron moving with a velocity of 2.05 × 10^{7} ms^{-1} is 3.548 × 10^{-11} m.

Question 2.21:

The mass of an electron is 9.1 × 10^{-31} kg. If its K.E. is 3.0 × 10^{-25} J, calculate its wavelength.

Answer

From de Broglie's equation,

$$\lambda = \frac{h}{mv}$$

Given,

Kinetic energy (K.E) of the electron = 3.0 × 10^{-25} J

$$\text{Since K.E} = \frac{1}{2}mv^2$$

$$\therefore \text{Velocity}(v) = \sqrt{\frac{2\text{K.E}}{m}}$$

$$= \sqrt{\frac{2(3.0\times10^{-25}\ \text{J})}{9.10939\times10^{-31}\ \text{kg}}}$$

$$= \sqrt{6.5866\times10^{4}}$$

$$v = 811.579\ \text{ms}^{-1}$$

Substituting the value in the expression of *λ:*

$$\lambda = \frac{6.626\times10^{-34}\ \text{Js}}{(9.10939\times10^{-31}\ \text{kg})(811.579\ \text{ms}^{-1})}$$

$$\lambda = 8.9625\times10^{-7}\ \text{m}$$

Hence, the wavelength of the electron is 8.9625 × 10^{-7} m.

Question 2.21:

The mass of an electron is 9.1 × 10^{-31} kg. If its K.E. is 3.0 × 10^{-25} J, calculate its wavelength.

Website: www.vidhyarjan.com *Email: contact@vidhyarjan.com* *Mobile: 9999 249717*

Head Office: 1/3-H-A-2, Street # 6, East Azad Nagar, Delhi-110051
(One Km from 'Welcome' Metro Station)

Answer

From de Broglie's equation,

$$\lambda = \frac{h}{mv}$$

Given,

Kinetic energy (K.E) of the electron = 3.0×10^{-25} J

$$\text{Since K.E} = \frac{1}{2}mv^2$$

$$\therefore \text{Velocity}(v) = \sqrt{\frac{2\text{K.E}}{m}}$$

$$= \sqrt{\frac{2(3.0\times10^{-25}\text{ J})}{9.10939\times10^{-31}\text{ kg}}}$$

$$= \sqrt{6.5866\times10^{4}}$$

$$v = 811.579\text{ ms}^{-1}$$

Substituting the value in the expression of λ:

$$\lambda = \frac{6.626\times10^{-34}\text{ Js}}{(9.10939\times10^{-31}\text{ kg})(811.579\text{ ms}^{-1})}$$

$$\lambda = 8.9625\times10^{-7}\text{ m}$$

Hence, the wavelength of the electron is 8.9625×10^{-7} m.

Question 2.23:

(i) Write the electronic configurations of the following ions: (a) H^- (b) Na^+ (c) O^{2-}(d) F^-

(ii) What are the atomic numbers of elements whose outermost electrons are represented by (a) $3s^1$ (b) $2p^3$ and (c) $3p^5$?

(iii) Which atoms are indicated by the following configurations?

(a) [He] $2s^1$ (b) [Ne] $3s^2\ 3p^3$ (c) [Ar] $4s^2\ 3d^1$.

Answer

(i) (a) H^- ion

The electronic configuration of H atom is $1s^1$.

A negative charge on the species indicates the gain of an electron by it.

∴ Electronic configuration of H^- = $1s^2$

(b) Na^+ ion

Website: www.vidhyarjan.com Email: contact@vidhyarjan.com Mobile: 9999 249717

Head Office: 1/3-H-A-2, Street # 6, East Azad Nagar, Delhi-110051
(One Km from 'Welcome' Metro Station)

The electronic configuration of Na atom is $1s^2\ 2s^2\ 2p^6\ 3s^1$.

A positive charge on the species indicates the loss of an electron by it.

∴ Electronic configuration of Na^+ = $1s^2\ 2s^2\ 2p^6\ 3s^0$ or $1s^2\ 2s^2\ 2p^6$

(c) O^{2-} ion

The electronic configuration of 0 atom is $1s^2\ 2s^2\ 2p^4$.

A dinegative charge on the species indicates that two electrons are gained by it.

∴ Electronic configuration of O^{2-} ion = $1s^2\ 2s^2\ p^6$

(d) F^- ion

The electronic configuration of F atom is $1s^2\ 2s^2\ 2p^5$.

A negative charge on the species indicates the gain of an electron by it.

∴ Electron configuration of F^- ion = $1s^2\ 2s^2\ 2p^6$

(ii) (a) $3s^1$

Completing the electron configuration of the element as

$1s^2\ 2s^2\ 2p^6\ 3s^1$.

∴ Number of electrons present in the atom of the element

= 2 + 2 + 6 + 1 = 11

∴ Atomic number of the element = 11

(b) $2p^3$

Completing the electron configuration of the element as

$1s^2\ 2s^2\ 2p^3$.

∴ Number of electrons present in the atom of the element = 2 + 2 + 3 = 7

∴ Atomic number of the element = 7

(c) $3p^5$

Completing the electron configuration of the element as

$1s^2\ 2s^2\ 2p^5$.

∴ Number of electrons present in the atom of the element = 2 + 2 + 5 = 9

∴ Atomic number of the element = 9

(iii) (a) [He] $2s^1$

The electronic configuration of the element is [He] $2s^1$ = $1s^2\ 2s^1$.

∴ Atomic number of the element = 3

Hence, the element with the electronic configuration [He] $2s^1$ is lithium (Li).

(b) [Ne] $3s^2\ 3p^3$

The electronic configuration of the element is [Ne] $3s^2\ 3p^3$= $1s^2\ 2s^2\ 2p^6\ 3s^2\ 3p^3$.

Website: www.vidhyarjan.com *Email: contact@vidhyarjan.com* *Mobile: 9999 249717*

Head Office: 1/3-H-A-2, Street # 6, East Azad Nagar, Delhi-110051
(One Km from 'Welcome' Metro Station)

∴ Atomic number of the element = 15

Hence, the element with the electronic configuration [Ne] $3s^2\ 3p^3$ is phosphorus (P).

(c) [Ar] $4s^2\ 3d^1$

The electronic configuration of the element is [Ar] $4s^2\ 3d^1 = 1s^2\ 2s^2\ 2p^6\ 3s^2\ 3p^6\ 4s^2\ 3d^1$.

∴ Atomic number of the element = 21

Hence, the element with the electronic configuration [Ar] $4s^2\ 3d^1$ is scandium (Sc).

Question 2.24:

What is the lowest value of *n* that allows g orbitals to exist?

Answer

For g-orbitals, $l = 4$.

As for any value '*n*' of principal quantum number, the Azimuthal quantum number (l) can have a value from zero to ($n - 1$).

∴ For $l = 4$, minimum value of $n = 5$

Question 2.25:

An electron is in one of the 3d orbitals. Give the possible values of n, l and m_l for this electron.

Answer

For the 3*d* orbital:

Principal quantum number (n) = 3

Azimuthal quantum number (l) = 2

Magnetic quantum number (m_l) = – 2, – 1, 0, 1, 2

Question 2.26:

An atom of an element contains 29 electrons and 35 neutrons. Deduce **(i)** the number of protons and **(ii)** the electronic configuration of the element.

Answer

(i) For an atom to be neutral, the number of protons is equal to the number of electrons.

∴ Number of protons in the atom of the given element = 29

(ii) The electronic configuration of the atom is

Website: www.vidhyarjan.com *Email: contact@vidhyarjan.com* *Mobile: 9999 249717*

Head Office: 1/3-H-A-2, Street # 6, East Azad Nagar, Delhi-110051
(One Km from 'Welcome' Metro Station)

$1s^2\ 2s^2\ 2p^6\ 3s^2\ 3p^6\ 4s^2\ 3d^{10}$.

Question 2.27:

Give the number of electrons in the species H_2^+, H_2 and O_2^+

Answer

H_2^+:

Number of electrons present in hydrogen molecule (H_2) = 1 + 1 = 2

∴ Number of electrons in H_2^+ = 2 – 1 = 1

H_2:

Number of electrons in H_2 = 1 + 1 = 2

O_2^+:

Number of electrons present in oxygen molecule (O_2) = 8 + 8 = 16

∴ Number of electrons in O_2^+ = 16 – 1 = 15

Question 2.28:

(i) An atomic orbital has n = 3. What are the possible values of l and m_l ?

(ii) List the quantum numbers (m_l and l) of electrons for 3d orbital.

(iii) Which of the following orbitals are possible?

1p, 2s, 2p and 3f

Answer

(i) n = 3 (Given)

For a given value of n, l can have values from 0 to (n – 1).

∴ For n = 3

l = 0, 1, 2

For a given value of l, m_l can have (2l + 1) values.

For l = 0, m = 0

l = 1, m = – 1, 0, 1

l = 2, m = – 2, – 1, 0, 1, 2

∴ For n = 3

l = 0, 1, 2

m_0 = 0

Website: www.vidhyarjan.com Email: contact@vidhyarjan.com Mobile: 9999 249717

Head Office: 1/3-H-A-2, Street # 6, East Azad Nagar, Delhi-110051
(One Km from 'Welcome' Metro Station)

m_1 = – 1, 0, 1

m_2 = – 2, – 1, 0, 1, 2

(ii) For 3*d* orbital, *l* = 2.

For a given value of *l*, m_l can have (2*l* + 1) values i.e., 5 values.

∴ For *l* = 2

m_2 = – 2, – 1, 0, 1, 2

(iii) Among the given orbitals only 2*s* and 2*p* are possible. 1*p* and 3*f* cannot exist.

For *p*-orbital, *l* = 1.

For a given value of *n*, *l* can have values from zero to (*n* – 1).

∴ For *l* is equal to 1, the minimum value of *n* is 2.

Similarly,

For *f*-orbital, *l* = 4.

For *l* = 4, the minimum value of *n* is 5.

Hence, 1*p* and 3*f* do not exist.

Question 2.29:

Using *s*, *p*, *d* notations, describe the orbital with the following quantum numbers.

(a) *n* = 1, *l* = 0; **(b)** *n* = 3; *l* =1 **(c)** *n* = 4; *l* = 2; **(d)** *n* = 4; *l* =3.

Answer

(a) *n* = 1, *l* = 0 (Given)

The orbital is 1*s.*

(b) For *n* = 3 and *l* = 1

The orbital is 3*p.*

(c) For *n* = 4 and *l* = 2

The orbital is 4*d.*

(d) For *n* = 4 and *l* = 3

The orbital is 4*f.*

Question 2.30:

Explain, giving reasons, which of the following sets of quantum numbers are **not** possible.

Website: www.vidhyarjan.com *Email: contact@vidhyarjan.com* *Mobile: 9999 249717*

Head Office: 1/3-H-A-2, Street # 6, East Azad Nagar, Delhi-110051
(One Km from 'Welcome' Metro Station)

a $n = 0$ $l = 0$ $m_l = 0$ $m_s = +\frac{1}{2}$

b $n = 1$ $l = 0$ $m_l = 0$ $m_s = -\frac{1}{2}$

c $n = 1$ $l = 1$ $m_l = 0$ $m_s = +\frac{1}{2}$

d $n = 2$ $l = 1$ $m_l = 0$ $m_s = -\frac{1}{2}$

e $n = 3$ $l = 3$ $m_l = -3$ $m_s = +\frac{1}{2}$

f $n = 3$ $l = 1$ $m_l = 0$ $m_s = +\frac{1}{2}$

Answer

(a) The given set of quantum numbers is not possible because the value of the principal quantum number (n) cannot be zero.

(b) The given set of quantum numbers is possible.

(c) The given set of quantum numbers is not possible.

For a given value of n, 'l' can have values from zero to (n – 1).

For n = 1, l = 0 and not 1.

(d) The given set of quantum numbers is possible.

(e) The given set of quantum numbers is not possible.

For n = 3,

l = 0 to (3 – 1)

l = 0 to 2 i.e., 0, 1, 2

(f) The given set of quantum numbers is possible.

Question 2.31:

How many electrons in an atom may have the following quantum numbers?**(a)** $n = 4$, $m_s = -\frac{1}{2}$ **(b)** $n = 3$, $l = 0$

Answer

Website: www.vidhyarjan.com *Email: contact@vidhyarjan.com* *Mobile: 9999 249717*

Head Office: 1/3-H-A-2, Street # 6, East Azad Nagar, Delhi-110051
(One Km from 'Welcome' Metro Station)

(a) Total number of electrons in an atom for a value of $n = 2n^2$

∴ For $n = 4$,

Total number of electrons = $2\ (4)^2$

= 32

The given element has a fully filled orbital as

$1s^2\ 2s^2\ 2p^6\ 3s^2\ 3p^6\ 4s^2\ 3d^{10}$.

Hence, all the electrons are paired.

∴ Number of electrons (having $n = 4$ and $m_s = -\frac{1}{2}$) = 16

(b) $n = 3$, $l = 0$ indicates that the electrons are present in the 3*s* orbital. Therefore, the number of electrons having $n = 3$ and $l = 0$ is 2.

Question 2.32:

Show that the circumference of the Bohr orbit for the hydrogen atom is an integral multiple of the de Broglie wavelength associated with the electron revolving around the orbit.

Answer

Since a hydrogen atom has only one electron, according to Bohr's postulate, the angular momentum of that electron is given by:

$$mvr = n\frac{h}{2\pi} \text{.....}(1)$$

Where,

$n = 1, 2, 3, \ldots$

According to de Broglie's equation:

$$\lambda = \frac{h}{mv}$$

$$\text{or } mv = \frac{h}{\lambda} \text{.....}(2)$$

Substituting the value of '*mv*' from expression (2) in expression (1):

$$\frac{hr}{\lambda} = n\frac{h}{2\pi}$$

$$\text{or } 2\pi r = n\lambda \text{.....}(3)$$

Website: www.vidhyarjan.com Email: contact@vidhyarjan.com Mobile: 9999 249717

Head Office: 1/3-H-A-2, Street # 6, East Azad Nagar, Delhi-110051
(One Km from 'Welcome' Metro Station)

Since '2π*r*' represents the circumference of the Bohr orbit (*r*), it is proved by equation (3) that the circumference of the Bohr orbit of the hydrogen atom is an integral multiple of de Broglie's wavelength associated with the electron revolving around the orbit.

Question 2.33:

What transition in the hydrogen spectrum would have the same wavelength as the Balmer transition n = 4 to n = 2 of He^+ spectrum?

Answer

For He^+ ion, the wave number $(\bar{\nu})$ associated with the Balmer transition, n = 4 to n = 2 is given by:

$$\bar{\nu} = \frac{1}{\lambda} = RZ^2\left(\frac{1}{n_1^2} - \frac{1}{n_2^2}\right)$$

Where,

n_1 = 2

n_2 = 4

Z = atomic number of helium

$$\bar{\nu} = \frac{1}{\lambda} = R(2)^2\left(\frac{1}{4} - \frac{1}{16}\right)$$

$$= 4R\left(\frac{4-1}{16}\right)$$

$$\bar{\nu} = \frac{1}{\lambda} = \frac{3R}{4}$$

$$\Rightarrow \lambda = \frac{4}{3R}$$

According to the question, the desired transition for hydrogen will have the same wavelength as that of He^+.

$$\Rightarrow R(1)^2\left[\frac{1}{n_1^2} - \frac{1}{n_2^2}\right] = \frac{3R}{4}$$

$$\left[\frac{1}{n_1^2} - \frac{1}{n_2^2}\right] = \frac{3}{4} \quad .....(1)$$

By hit and trail method, the equality given by equation (1) is true only when

Website: www.vidhyarjan.com Email: contact@vidhyarjan.com Mobile: 9999 249717

Head Office: 1/3-H-A-2, Street # 6, East Azad Nagar, Delhi-110051
(One Km from 'Welcome' Metro Station)

n_1 = 1and n_2 = 2.

∴ The transition for n_2 = 2 to n = 1 in hydrogen spectrum would have the same wavelength as Balmer transition n = 4 to n = 2 of He^+ spectrum.

Question 2.34:

Calculate the energy required for the process

$$He^+_{(g)} \rightarrow He^{2+}_{(g)} + e^-$$

The ionization energy for the H atom in the ground state is 2.18 ×10^{-18} J $atom^{-1}$

Answer

Energy associated with hydrogen-like species is given by,

$$E_n = -2.18\times10^{-18}\left(\frac{Z^2}{n^2}\right)\text{J}$$

For ground state of hydrogen atom,

$$\Delta E = E_\infty - E_1$$

$$= 0 - \left[-2.18\times10^{-18}\left\{\frac{(1)^2}{(1)^2}\right\}\right]\text{J}$$

$$\Delta E = 2.18\times10^{-18}\ \text{J}$$

For the given process,

$$He^+_{(g)} \rightarrow He^{2+}_{(g)} + e^-$$

An electron is removed from n = 1 to n = ∞.

$$\Delta E = E_\infty - E_1$$

$$= 0 - \left[-2.18\times10^{-18}\left\{\frac{(2)^2}{(1)^2}\right\}\right]$$

$$\Delta E = 8.72\times10^{-18}\ \text{J}$$

∴ The energy required for the process is 8.72×10^{-18} J.

Question 2.35:

If the diameter of a carbon atom is 0.15 nm, calculate the number of carbon atoms which can be placed side by side in a straight line across length of scale of length 20 cm long.

Website: www.vidhyarjan.com Email: contact@vidhyarjan.com Mobile: 9999 249717

Head Office: 1/3-H-A-2, Street # 6, East Azad Nagar, Delhi-110051
(One Km from 'Welcome' Metro Station)

Answer

1 m = 100 cm

1 cm = 10^{-2} m

Length of the scale = 20 cm

= 20 × 10^{-2} m

Diameter of a carbon atom = 0.15 nm

= 0.15 × 10^{-9} m

One carbon atom occupies 0.15 × 10^{-9} m.

∴ Number of carbon atoms that can be placed in a straight line

$$= \frac{20\times10^{-2}\,\text{m}}{0.15\times10^{-9}\,\text{m}}$$

$$= 133.33\times10^{7}$$

$$= 1.33\times10^{9}$$

Question 2.36:

2 × 10^{8} atoms of carbon are arranged side by side. Calculate the radius of carbon atom if the length of this arrangement is 2.4 cm.

Answer

Length of the given arrangement = 2.4 cm

Number of carbon atoms present = 2 × 10^{8}

∴ Diameter of carbon atom

$$= \frac{2.4\times10^{-2}\ \text{m}}{2\times10^{8}}$$

$$= 1.2\times10^{-10}\ \text{m}$$

$$\therefore \text{Radius of carbon atom} = \frac{\text{Diameter}}{2}$$

$$= \frac{1.2\times10^{-10}\ \text{m}}{2}$$

$$= 6.0\times10^{-11}\ \text{m}$$

Question 2.37:

Website: www.vidhyarjan.com Email: contact@vidhyarjan.com Mobile: 9999 249717

Head Office: 1/3-H-A-2, Street # 6, East Azad Nagar, Delhi-110051
(One Km from 'Welcome' Metro Station)

The diameter of zinc atom is $2.6\,\mathring{A}$ .Calculate (a) radius of zinc atom in pm and (b) number of atoms present in a length of 1.6 cm if the zinc atoms are arranged side by side lengthwise.

Answer

(a) Radius of zinc atom $= \frac{\text{Diameter}}{2}$

$$= \frac{2.6\,\mathring{A}}{2}$$

$$= 1.3 \times 10^{-10}\ \text{m}$$

$$= 130 \times 10^{-12}\ \text{m} = 130\ \text{pm}$$

(b) Length of the arrangement = 1.6 cm

= 1.6×10^{-2} m

Diameter of zinc atom = 2.6×10^{-10} m

∴ Number of zinc atoms present in the arrangement

$$= \frac{1.6 \times 10^{-2}\ \text{m}}{2.6 \times 10^{-10}\ \text{m}}$$

$$= 0.6153 \times 10^{8}\ \text{m}$$

$$= 6.153 \times 10^{7}$$

Question 2.38:

A certain particle carries 2.5×10^{-16}C of static electric charge. Calculate the number of electrons present in it.

Answer

Charge on one electron = 1.6022×10^{-19} C

⇒ 1.6022×10^{-19}C charge is carried by 1 electron.

∴ Number of electrons carrying a charge of 2.5×10^{-16} C

$$= \frac{1}{1.6022 \times 10^{-19}\,\text{C}}\left(2.5 \times 10^{-16}\,\text{C}\right)$$

$$= 1.560 \times 10^{3}\,\text{C}$$

$$= 1560\ \text{C}$$

Website: www.vidhyarjan.com Email: contact@vidhyarjan.com Mobile: 9999 249717

Head Office: 1/3-H-A-2, Street # 6, East Azad Nagar, Delhi-110051
(One Km from 'Welcome' Metro Station)

Question 2.39:

In Milikan's experiment, static electric charge on the oil drops has been obtained by shining X-rays. If the static electric charge on the oil drop is -1.282×10^{-18}C, calculate the number of electrons present on it.

Answer

Charge on the oil drop = 1.282×10^{-18}C

Charge on one electron = 1.6022×10^{-19}C

∴Number of electrons present on the oil drop

$$= \frac{1.282 \times 10^{-18}\text{C}}{1.6022 \times 10^{-19}\text{C}}$$

$$= 0.8001 \times 10^{1}$$

$$= 8.0$$

Question 2.40:

In Rutherford's experiment, generally the thin foil of heavy atoms, like gold, platinum etc. have been used to be bombarded by the α-particles. If the thin foil of light atoms like aluminium etc. is used, what difference would be observed from the above results?

Answer

A thin foil of lighter atoms will not give the same results as given with the foil of heavier atoms.

Lighter atoms would be able to carry very little positive charge. Hence, they will not cause enough deflection of α-particles (positively charged).

Question 2.41:

Symbols $^{79}_{35}\text{Br}$ and ^{79}Br can be written, whereas symbols $^{35}_{79}\text{Br}$ and ^{35}Br are **not** acceptable. Answer briefly.

Answer

The general convention of representing an element along with its atomic mass (*A*) and atomic number (*Z*) is $^{A}_{Z}\text{X}$.

Website: www.vidhyarjan.com Email: contact@vidhyarjan.com Mobile: 9999 249717

Head Office: 1/3-H-A-2, Street # 6, East Azad Nagar, Delhi-110051
(One Km from 'Welcome' Metro Station)

Hence, ${}^{79}_{35}Br$ is acceptable but ${}^{35}_{79}Br$ is not acceptable.

${}^{79}Br$ can be written but ${}^{35}Br$ cannot be written because the atomic number of an element is constant, but the atomic mass of an element depends upon the relative abundance of its isotopes. Hence, it is necessary to mention the atomic mass of an element

Question 2.42:

An element with mass number 81 contains 31.7% more neutrons as compared to protons. Assign the atomic symbol.

Answer

Let the number of protons in the element be *x.*

∴ Number of neutrons in the element

= *x* + 31.7% of *x*

= *x* + 0.317 *x*

= 1.317 *x*

According to the question,

Mass number of the element = 81

∴ (Number of protons + number of neutrons) = 81

$$\Rightarrow x + 1.317x = 81$$
$$2.317x = 81$$
$$x = \frac{81}{2.317}$$
$$= 34.95$$
$$\therefore x \simeq 35$$

Hence, the number of protons in the element i.e., *x* is 35.

Since the atomic number of an atom is defined as the number of protons present in its nucleus, the atomic number of the given element is 35.

∴ The atomic symbol of the element is ${}^{81}_{35}Br$.

Question 2.43:

An ion with mass number 37 possesses one unit of negative charge. If the ion contains 11.1% more neutrons than the electrons, find the symbol of the ion.

Website: www.vidhyarjan.com Email: contact@vidhyarjan.com Mobile: 9999 249717

Head Office: 1/3-H-A-2, Street # 6, East Azad Nagar, Delhi-110051
(One Km from 'Welcome' Metro Station)

Answer

Let the number of electrons in the ion carrying a negative charge be *x.*

Then,

Number of neutrons present

= x + 11.1% of x

= x + 0.111 x

= 1.111 x

Number of electrons in the neutral atom = (x – 1)

(When an ion carries a negative charge, it carries an extra electron)

∴ Number of protons in the neutral atom = x – 1

Given,

Mass number of the ion = 37

∴ (x – 1) + 1.111x = 37

2.111x = 38

x = 18

∴The symbol of the ion is $^{37}_{17}Cl^{-}$.

Question 2.44:

An ion with mass number 56 contains 3 units of positive charge and 30.4% more neutrons than electrons. Assign the symbol to this ion.

Answer

Let the number of electrons present in ion A^{3+} be x.

∴ Number of neutrons in it = x + 30.4% of x = 1.304 x

Since the ion is tripositive,

⇒ Number of electrons in neutral atom = x + 3

∴ Number of protons in neutral atom = x + 3

Given,

Mass number of the ion = 56

Website: www.vidhyarjan.com Email: contact@vidhyarjan.com Mobile: 9999 249717

Head Office: 1/3-H-A-2, Street # 6, East Azad Nagar, Delhi-110051
(One Km from 'Welcome' Metro Station)

$$\therefore (x+3)+(1.304x)=56$$
$$2.304x=53$$
$$x=\frac{53}{2.304}$$
$$x=23$$

∴ Number of protons = x + 3 = 23 + 3 = 26

∴ The symbol of the ion $^{56}_{26}Fe^{3+}$.

Question 2.45:

Arrange the following type of radiations in increasing order of frequency: (a) radiation from microwave oven (b) amber light from traffic signal (c) radiation from FM radio (d) cosmic rays from outer space and (e) X-rays.

Answer

The increasing order of frequency is as follows:

Radiation from FM radio < amber light < radiation from microwave oven < X- rays < cosmic rays

The increasing order of wavelength is as follows:

Cosmic rays < X-rays < radiation from microwave ovens < amber light < radiation of FM radio

Question 2.46:

Nitrogen laser produces a radiation at a wavelength of 337.1 nm. If the number of photons emitted is 5.6×10^{24}, calculate the power of this laser.

Answer

Power of laser = Energy with which it emits photons

Power $= E = \frac{Nhc}{\lambda}$

Where,

N = number of photons emitted

h = Planck's constant

c = velocity of radiation

λ = wavelength of radiation

Website: www.vidhyarjan.com Email: contact@vidhyarjan.com Mobile: 9999 249717

Head Office: 1/3-H-A-2, Street # 6, East Azad Nagar, Delhi-110051
(One Km from 'Welcome' Metro Station)

Substituting the values in the given expression of Energy (*E*):

$$E = \frac{(5.6\times10^{24})(6.626\times10^{-34}\ \text{Js})(3\times10^{8}\ \text{ms}^{-1})}{(337.1\times10^{-9}\ \text{m})}$$

$= 0.3302 \times 10^{7}$ J

$= 3.33 \times 10^{6}$ J

Hence, the power of the laser is 3.33×10^{6} J.

Question 2.47:

Neon gas is generally used in the sign boards. If it emits strongly at 616 nm, calculate (a) the frequency of emission, (b) distance traveled by this radiation in 30 s (c) energy of quantum and (d) number of quanta present if it produces 2 J of energy.

Answer

Wavelength of radiation emitted = 616 nm = 616×10^{-9} m (Given)

(a) Frequency of emission (ν)

$$\nu = \frac{c}{\lambda}$$

Where,

c = velocity of radiation

λ = wavelength of radiation

Substituting the values in the given expression of (ν):

$$\nu = \frac{3.0\times10^{8}\ \text{m/s}}{616\times10^{-9}\ \text{m}}$$

$= 4.87 \times 10^{8} \times 10^{9} \times 10^{-3}\ \text{s}^{-1}$

$\nu = 4.87 \times 10^{14}\ \text{s}^{-1}$

Frequency of emission (ν) = $4.87 \times 10^{14}\ \text{s}^{-1}$

(b) Velocity of radiation, (c) = $3.0 \times 10^{8}\ \text{ms}^{-1}$

Distance travelled by this radiation in 30 s

$= (3.0 \times 10^{8}\ \text{ms}^{-1})\ (30\ \text{s})$

$= 9.0 \times 10^{9}$ m

(c) Energy of quantum (E) = hν

$(6.626 \times 10^{-34}\ \text{Js})\ (4.87 \times 10^{14}\ \text{s}^{-1})$

Website: www.vidhyarjan.com Email: contact@vidhyarjan.com Mobile: 9999 249717

Head Office: 1/3-H-A-2, Street # 6, East Azad Nagar, Delhi-110051
(One Km from 'Welcome' Metro Station)

Energy of quantum (E) = 32.27×10^{-20} J

(d) Energy of one photon (quantum) = 32.27×10^{-20} J

Therefore, 32.27×10^{-20} J of energy is present in 1 quantum.

Number of quanta in 2 J of energy

$$= \frac{2\text{J}}{32.27 \times 10^{-20}\text{J}}$$

$= 6.19 \times 10^{18}$

$= 6.2 \times 10^{18}$

Question 2.48:

In astronomical observations, signals observed from the distant stars are generally weak. If the photon detector receives a total of 3.15×10^{-18} J from the radiations of 600 nm, calculate the number of photons received by the detector.

Answer

From the expression of energy of one photon (*E*),

$$E = \frac{hc}{\lambda}$$

Where,

λ = wavelength of radiation

h = Planck's constant

c = velocity of radiation

Substituting the values in the given expression of *E:*

$$E = \frac{\left(6.626 \times 10^{-34}\ \text{Js}\right)\left(3 \times 10^{8}\ \text{ms}^{-1}\right)}{\left(600 \times 10^{-9}\ \text{m}\right)}$$

$E = 3.313 \times 10^{-19}$ J

Energy of one photon = 3.313×10^{-19} J

Number of photons received with 3.15×10^{-18} J energy

$$= \frac{3.15 \times 10^{-18}\ \text{J}}{3.313 \times 10^{-19}\ \text{J}}$$

= 9.5

≈ 10

Website: www.vidhyarjan.com Email: contact@vidhyarjan.com Mobile: 9999 249717

Head Office: 1/3-H-A-2, Street # 6, East Azad Nagar, Delhi-110051
(One Km from 'Welcome' Metro Station)

Question 2.49:

Lifetimes of the molecules in the excited states are often measured by using pulsed radiation source of duration nearly in the nano second range. If the radiation source has the duration of 2 ns and the number of photons emitted during the pulse source is 2.5×10^{15}, calculate the energy of the source.

Answer

Frequency of radiation (v),

$$v = \frac{1}{2.0 \times 10^{-9}\ \text{s}}$$

$v = 5.0 \times 10^{8}\ \text{s}^{-1}$

Energy (E) of source = Nhv

Where,

N = number of photons emitted

h = Planck's constant

v = frequency of radiation

Substituting the values in the given expression of (E):

$E = (2.5 \times 10^{15})\ (6.626 \times 10^{-34}\ \text{Js})\ (5.0 \times 10^{8}\ \text{s}^{-1})$

$E = 8.282 \times 10^{-10}$ J

Hence, the energy of the source (E) is 8.282×10^{-10} J.

Question 2.49:

Lifetimes of the molecules in the excited states are often measured by using pulsed radiation source of duration nearly in the nano second range. If the radiation source has the duration of 2 ns and the number of photons emitted during the pulse source is 2.5×10^{15}, calculate the energy of the source.

Answer

Frequency of radiation (v),

$$v = \frac{1}{2.0 \times 10^{-9}\ \text{s}}$$

$v = 5.0 \times 10^{8}\ \text{s}^{-1}$

Energy (E) of source = Nhv

Where,

Website: www.vidhyarjan.com *Email: contact@vidhyarjan.com* *Mobile: 9999 249717*

Head Office: 1/3-H-A-2, Street # 6, East Azad Nagar, Delhi-110051
(One Km from 'Welcome' Metro Station)

N = number of photons emitted

h = Planck's constant

v = frequency of radiation

Substituting the values in the given expression of (*E*):

$E = (2.5 \times 10^{15})\ (6.626 \times 10^{-34}\ \text{Js})\ (5.0 \times 10^{8}\ \text{s}^{-1})$

$E = 8.282 \times 10^{-10}$ J

Hence, the energy of the source (*E*) is 8.282×10^{-10} J.

Question 2.51:

The work function for caesium atom is 1.9 eV. Calculate (a) the threshold wavelength and (b) the threshold frequency of the radiation. If the caesium element is irradiated with a wavelength 500 nm, calculate the kinetic energy and the velocity of the ejected photoelectron.

Answer

It is given that the work function (W_0) for caesium atom is 1.9 eV.

(a) From the expression, $W_0 = \frac{hc}{\lambda_0}$, we get:

$$\lambda_0 = \frac{hc}{W_0}$$

Where,

λ_0 = threshold wavelength

h = Planck's constant

c = velocity of radiation

Substituting the values in the given expression of (λ_0):

$$\lambda_0 = \frac{(6.626 \times 10^{-34}\ \text{Js})(3.0 \times 10^{8}\ \text{ms}^{-1})}{1.9 \times 1.602 \times 10^{-19}\ \text{J}}$$

$\lambda_0 = 6.53 \times 10^{-7}$ m

Hence, the threshold wavelength λ_0 is 653 nm.

(b) From the expression, $W_0 = h\nu_0$, we get:

Website: www.vidhyarjan.com Email: contact@vidhyarjan.com Mobile: 9999 249717

Head Office: 1/3-H-A-2, Street # 6, East Azad Nagar, Delhi-110051
(One Km from 'Welcome' Metro Station)

$$\nu_0 = \frac{W_0}{h}$$

Where,

ν_0 = threshold frequency

h = Planck's constant

Substituting the values in the given expression of ν_0:

$$\nu_0 = \frac{1.9 \times 1.602 \times 10^{-19}\ J}{6.626 \times 10^{-34}\ Js}$$

(1 eV = 1.602 × 10^{-19} J)

ν_0 = 4.593 × 10^{14} s^{-1}

Hence, the threshold frequency of radiation (ν_0) is 4.593 × 10^{14} s^{-1}.

(c) According to the question:

Wavelength used in irradiation (λ) = 500 nm

Kinetic energy = h (ν – ν_0)

$$= hc\left(\frac{1}{\lambda} - \frac{1}{\lambda_0}\right)$$

$$= \left(6.626 \times 10^{-34}\ Js\right)\left(3.0 \times 10^{8}\ ms^{-1}\right)\left(\frac{\lambda_0 - \lambda}{\lambda\lambda_0}\right)$$

$$= \left(1.9878 \times^{-26}\ Jm\right)\left[\frac{(653-500)10^{-9}\,m}{(653)(500)10^{-18}\ m^2}\right]$$

$$= \frac{\left(1.9878 \times 10^{-26}\right)\left(153 \times 10^{9}\right)}{(653)(500)} J$$

= 9.3149 × 10^{-20} J

Kinetic energy of the ejected photoelectron = 9.3149 × 10^{-20}J

Since K.E $= \frac{1}{2}mv^2 = 9.3149 \times 10^{-20}\ J$

$$v = \sqrt{\frac{2\left(9.3149 \times 10^{-20}\ J\right)}{9.10939 \times 10^{-31}\ kg}}$$

$$= \sqrt{2.0451 \times 10^{11}\ m^2 s^{-2}}$$

Website: www.vidhyarjan.com Email: contact@vidhyarjan.com Mobile: 9999 249717

Head Office: 1/3-H-A-2, Street # 6, East Azad Nagar, Delhi-110051
(One Km from 'Welcome' Metro Station)

$v = 4.52 \times 10^5$ ms^{-1}

Hence, the velocity of the ejected photoelectron (v) is 4.52×10^5 ms^{-1}.

Question 2.52:

Following results are observed when sodium metal is irradiated with different wavelengths. Calculate (a) threshold wavelength and, (b) Planck's constant.

λ (nm)	500	450	400
$v \times 10^{-5}$ (cm s^{-1})	2.55	4.35	5.35

Answer

(a) Assuming the threshold wavelength to be λ_0 nm $\left(=\lambda_0 \times 10^{-9}\,\text{m}\right)$, the kinetic energy of the radiation is given as:

$$\text{h}\left(\nu - \nu_0\right) = \frac{1}{2}mv^2$$

Three different equalities can be formed by the given value as:

$$\text{h}c\left(\frac{1}{\lambda} - \frac{1}{\lambda_0}\right) = \frac{1}{2}mv^2$$

$$\text{h}c\left(\frac{1}{500 \times 10^9} - \frac{1}{\lambda_0 \times 10^{-9}\,\text{m}}\right) = \frac{1}{2}m\left(2.55 \times 10^{+5} \times 10^{-2}\,\text{ms}^{-1}\right)$$

$$\frac{\text{h}c}{10^{-9}\,\text{m}}\left[\frac{1}{500} - \frac{1}{\lambda_0}\right] = \frac{1}{2}m\left(2.55 \times 10^{+3}\ \text{ms}^{-1}\right)^2 \qquad (1)$$

Similarly,

$$\frac{\text{h}c}{10^{-9}\,\text{m}}\left[\frac{1}{450} - \frac{1}{\lambda_0}\right] = \frac{1}{2}m\left(3.45 \times 10^{+3}\ \text{ms}^{-1}\right)^2 \qquad (2)$$

$$\frac{\text{h}c}{10^{-9}\,\text{m}}\left[\frac{1}{400} - \frac{1}{\lambda_0}\right] = \frac{1}{2}m\left(5.35 \times 10^{+3}\ \text{ms}^{-1}\right)^2 \qquad (3)$$

Dividing equation (3) by equation (1):

Website: www.vidhyarjan.com Email: contact@vidhyarjan.com Mobile: 9999 249717

Head Office: 1/3-H-A-2, Street # 6, East Azad Nagar, Delhi-110051
(One Km from 'Welcome' Metro Station)

$$\frac{\left[\frac{\lambda_0 - 400}{400\lambda_0}\right]}{\left[\frac{\lambda_0 - 500}{500\lambda_0}\right]} = \frac{\left(5.35\times10^{+3}\ \text{ms}^{-1}\right)^2}{\left(2.55\times10^{+3}\ \text{ms}^{-1}\right)^2}$$

$$\frac{5\lambda_0 - 2000}{4\lambda_0 - 2000} = \left(\frac{5.35}{2.55}\right)^2 = \frac{28.6225}{6.5025}$$

$$\frac{5\lambda_0 - 2000}{4\lambda_0 - 2000} = 4.40177$$

$$17.6070\lambda_0 - 5\lambda_0 = 8803.537 - 2000$$

$$\lambda_0 = \frac{6805.537}{12.607}$$

$$\lambda_0 = 539.8\ \text{nm}$$

$$\lambda_0 \simeq 540\ \text{nm}$$

$\therefore$ Threshold wavelength (λ_0) = 540 nm

Note: part (b) of the question is not done due to the incorrect values of velocity given in the question.

$$\frac{5\lambda_0 - 2000}{4\lambda_0 - 2000} = \left(\frac{5.35}{2.55}\right)^2 = \frac{28.6225}{6.5025}$$

$$\frac{5\lambda_0 - 2000}{4\lambda_0 - 2000} = 4.40177$$

$$17.6070\lambda_0 - 5\lambda_0 = 8803.537 - 2000$$

$$\lambda_0 = \frac{6805.537}{12.607}$$

$$\lambda_0 = 539.8\ \text{nm}$$

$$\lambda_0 \simeq 540\ \text{nm}$$

Question 2.53:

The ejection of the photoelectron from the silver metal in the photoelectric effect experiment can be stopped by applying the voltage of 0.35 V when the radiation 256.7 nm is used. Calculate the work function for silver metal.

Answer

Website: www.vidhyarjan.com *Email: contact@vidhyarjan.com* *Mobile: 9999 249717*

Head Office: 1/3-H-A-2, Street # 6, East Azad Nagar, Delhi-110051
(One Km from 'Welcome' Metro Station)

From the principle of conservation of energy, the energy of an incident photon (*E*) is equal to the sum of the work function (W_0) of radiation and its kinetic energy (K.E) i.e.,

$E = W_0 + K.E$

$\Rightarrow W_0 = E - K.E$

Energy of incident photon (*E*) $= \frac{hc}{\lambda}$

Where,

c = velocity of radiation

h = Planck's constant

λ = wavelength of radiation

Substituting the values in the given expression of *E:*

$$E = \frac{(6.626 \times 10^{-34}\ \text{Js})(3.0 \times 10^{8}\ \text{ms}^{-1})}{256.7 \times 10^{-9}\ \text{m}}$$

$$= 7.744 \times 10^{-19}\ \text{J}$$

$$= \frac{7.744 \times 10^{-19}}{1.602 \times 10^{-19}}\ \text{eV}$$

E = 4.83 eV

The potential applied to silver metal changes to kinetic energy (K.E) of the photoelectron. Hence,

K.E = 0.35 V

K.E = 0.35 eV

∴ Work function, $W_0 = E - K.E$

= 4.83 eV – 0.35 eV

= 4.48 eV

Website: www.vidhyarjan.com Email: contact@vidhyarjan.com Mobile: 9999 249717

Head Office: 1/3-H-A-2, Street # 6, East Azad Nagar, Delhi-110051
(One Km from 'Welcome' Metro Station)

$$\frac{5\lambda_0 - 2000}{4\lambda_0 - 2000} = \left(\frac{5.35}{2.55}\right)^2 = \frac{28.6225}{6.5025}$$

$$\frac{5\lambda_0 - 2000}{4\lambda_0 - 2000} = 4.40177$$

$$17.6070\lambda_0 - 5\lambda_0 = 8803.537 - 2000$$

$$\lambda_0 = \frac{6805.537}{12.607}$$

$$\lambda_0 = 539.8 \text{ nm}$$

$$\lambda_0 \simeq 540 \text{ nm}$$

Question 2.54:

If the photon of the wavelength 150 pm strikes an atom and one of its inner bound electrons is ejected out with a velocity of 1.5×10^7 ms^{-1}, calculate the energy with which it is bound to the nucleus.

Answer

Energy of incident photon (*E*) is given by,

$$E = \frac{hc}{\lambda}$$

$$= \frac{(6.626 \times 10^{-34} \text{ Js})(3.0 \times 10^8 \text{ ms}^{-1})}{(150 \times 10^{-12} \text{ m})}$$

$$= 1.3252 \times 10^{-15} \text{ J}$$

$$\simeq 13.252 \times 10^{-16} \text{ J}$$

Energy of the electron ejected (K.E)

$$= \frac{1}{2} m_e v^2$$

$$= \frac{1}{2}(9.10939 \times 10^{-31} \text{ kg})(1.5 \times 10^7 \text{ ms}^{-1})^2$$

$= 10.2480 \times 10^{-17}$ J

$= 1.025 \times 10^{-16}$ J

Hence, the energy with which the electron is bound to the nucleus can be obtained as:

$= E$ – K.E

$= 13.252 \times 10^{-16}$ J – 1.025×10^{-16} J

Website: www.vidhyarjan.com Email: contact@vidhyarjan.com Mobile: 9999 249717

Head Office: 1/3-H-A-2, Street # 6, East Azad Nagar, Delhi-110051
(One Km from 'Welcome' Metro Station)

= 12.227 × 10^{-16} J

$$= \frac{12.227 \times 10^{-16}}{1.602 \times 10^{-19}} \text{eV}$$

$$= 7.6 \times 10^{3} \text{ eV}$$

$$\frac{5\lambda_0 - 2000}{4\lambda_0 - 2000} = \left(\frac{5.35}{2.55}\right)^2 = \frac{28.6225}{6.5025}$$

$$\frac{5\lambda_0 - 2000}{4\lambda_0 - 2000} = 4.40177$$

$$17.6070\lambda_0 - 5\lambda_0 = 8803.537 - 2000$$

$$\lambda_0 = \frac{6805.537}{12.607}$$

$$\lambda_0 = 539.8 \text{ nm}$$

$$\lambda_0 \simeq 540 \text{ nm}$$

Question 2.55:

Emission transitions in the Paschen series end at orbit *n* = 3 and start from orbit n and can be represented as $v = 3.29 \times 10^{15}$ (Hz) $[1/3^2 - 1/n^2]$

Calculate the value of *n* if the transition is observed at 1285 nm. Find the region of the spectrum.

Answer

Wavelength of transition = 1285 nm

= 1285 × 10^{-9} m (Given)

$$v = 3.29 \times 10^{15}\left(\frac{1}{3^2} - \frac{1}{n^2}\right) \text{(Given)}$$

Since $v = \frac{c}{\lambda}$

$$= \frac{3.0 \times 10^{8} \text{ ms}^{-1}}{1285 \times 10^{-9} \text{ m}}$$

v = 2.33 × 10^{14} s^{-1}

Substituting the value of *v* in the given expression,

Website: www.vidhyarjan.com Email: contact@vidhyarjan.com Mobile: 9999 249717

Head Office: 1/3-H-A-2, Street # 6, East Azad Nagar, Delhi-110051
(One Km from 'Welcome' Metro Station)

$$3.29\times10^{15}\left(\frac{1}{9}-\frac{1}{n^2}\right)=2.33\times10^{14}$$

$$\frac{1}{9}-\frac{1}{n^2}=\frac{2.33\times10^{14}}{3.29\times10^{15}}$$

$$\frac{1}{9}-0.7082\times10^{-1}=\frac{1}{n^2}$$

$$\Rightarrow\frac{1}{n^2}=1.1\times10^{-1}-0.7082\times10^{-1}$$

$$\frac{1}{n^2}=4.029\times10^{-2}$$

$$n=\sqrt{\frac{1}{4.029\times10^{-2}}}$$

n = 4.98

$n \approx 5$

Hence, for the transition to be observed at 1285 nm, n = 5.

The spectrum lies in the infra-red region.

Question 2.56:

Calculate the wavelength for the emission transition if it starts from the orbit having radius 1.3225 nm and ends at 211.6 pm. Name the series to which this transition belongs and the region of the spectrum.

Answer

The radius of the nth orbit of hydrogen-like particles is given by,

$$r=\frac{0.529\,n^2}{Z}\text{ Å}$$

$$r=\frac{52.9\,n^2}{Z}\text{ pm}$$

For radius (r_1) = 1.3225 nm

= 1.32225×10^{-9} m

= 1322.25×10^{-12} m

= 1322.25 pm

Website: www.vidhyarjan.com Email: contact@vidhyarjan.com Mobile: 9999 249717

Head Office: 1/3-H-A-2, Street # 6, East Azad Nagar, Delhi-110051
(One Km from 'Welcome' Metro Station)

$$n_1^2 = \frac{r_1 Z}{52.9}$$

$$n_1^2 = \frac{1322.25 Z}{52.9}$$

Similarly,

$$n_2^2 = \frac{211.6 Z}{52.9}$$

$$\frac{n_1^2}{n_2^2} = \frac{1322.5}{211.6}$$

$$\frac{n_1^2}{n_2^2} = 6.25$$

$$\frac{n_1}{n_2} = 2.5$$

$$\frac{n_1}{n_2} = \frac{25}{10} = \frac{5}{2}$$

$\Rightarrow n_1 = 5$ and $n_2 = 2$

Thus, the transition is from the 5th orbit to the 2nd orbit. It belongs to the Balmer series.

Wave number $(\bar{\nu})$ for the transition is given by,

$1.097 \times 10^7\ m^{-1} \left(\frac{1}{2^2} - \frac{1}{5^2}\right)$

$$= 1.097 \times 10^7\ m^{-1} \left(\frac{21}{100}\right)$$

$= 2.303 \times 10^6\ m^{-1}$

$\therefore$ Wavelength (λ) associated with the emission transition is given by,

$$\lambda = \frac{1}{\bar{\nu}}$$

$$= \frac{1}{2.303 \times 10^6\ m^{-1}}$$

$= 0.434 \times 10^{-6}$ m

$\lambda = 434$ nm

Question 2.57:

Website: www.vidhyarjan.com Email: contact@vidhyarjan.com Mobile: 9999 249717

Head Office: 1/3-H-A-2, Street # 6, East Azad Nagar, Delhi-110051
(One Km from 'Welcome' Metro Station)

Dual behaviour of matter proposed by de Broglie led to the discovery of electron microscope often used for the highly magnified images of biological molecules and other type of material. If the velocity of the electron in this microscope is 1.6×10^6 ms^{-1}, calculate de Broglie wavelength associated with this electron.

Answer

From de Broglie's equation,

$$\lambda = \frac{h}{mv}$$

$$\lambda = \frac{6.626 \times 10^{-34}\ \text{Js}}{(9.10939 \times 10^{-31}\ \text{kg})(1.6 \times 10^{6}\ \text{ms}^{-1})}$$

$= 4.55 \times 10^{-10}$ m

λ = 455 pm

∴ de Broglie's wavelength associated with the electron is 455 pm.

Question 2.58:

Similar to electron diffraction, neutron diffraction microscope is also used for the determination of the structure of molecules. If the wavelength used here is 800 pm, calculate the characteristic velocity associated with the neutron.

Answer

From de Broglie's equation,

$$\lambda = \frac{h}{mv}$$

$$v = \frac{h}{m\lambda}$$

Where,

v = velocity of particle (neutron)

h = Planck's constant

m = mass of particle (neutron)

λ = wavelength

Substituting the values in the expression of velocity (*v*),

$$v = \frac{6.626 \times 10^{-34}\ \text{Js}}{(1.67493 \times 10^{-27}\ \text{kg})(800 \times 10^{-12}\ \text{m})}$$

Website: www.vidhyarjan.com Email: contact@vidhyarjan.com Mobile: 9999 249717

Head Office: 1/3-H-A-2, Street # 6, East Azad Nagar, Delhi-110051
(One Km from 'Welcome' Metro Station)

$= 4.94 \times 10^2$ ms^{-1}

$v = 494$ ms^{-1}

∴ Velocity associated with the neutron = 494 ms^{-1}

Question 2.59:

If the velocity of the electron in Bohr's first orbit is 2.19×10^6 ms^{-1}, calculate the de Broglie wavelength associated with it.

Answer

According to de Broglie's equation,

$$\lambda = \frac{h}{mv}$$

Where,

λ = wavelength associated with the electron

h = Planck's constant

m = mass of electron

v = velocity of electron

Substituting the values in the expression of *λ:*

$$\lambda = \frac{6.626 \times 10^{-34}\ \text{Js}}{(9.10939 \times 10^{-31}\ \text{kg})(2.19 \times 10^{6}\ \text{ms}^{-1})}$$

$$= 3.32 \times 10^{-10}\,\text{m} = 3.32 \times 10^{-10}\ \text{m} \times \frac{100}{100}$$

$$= 332 \times 10^{-12}\ \text{m}$$

λ = 332 pm

∴ Wavelength associated with the electron = 332 pm

Question 2.60:

The velocity associated with a proton moving in a potential difference of 1000 V is 4.37×10^5 ms^{-1}. If the hockey ball of mass 0.1 kg is moving with this velocity, calculate the wavelength associated with this velocity.

Answer

According to de Broglie's expression,

$$\lambda = \frac{h}{mv}$$

Website: www.vidhyarjan.com Email: contact@vidhyarjan.com Mobile: 9999 249717

Head Office: 1/3-H-A-2, Street # 6, East Azad Nagar, Delhi-110051
(One Km from 'Welcome' Metro Station)

Substituting the values in the expression,

$$\lambda = \frac{6.626\times10^{-34}\ \text{Js}}{(0.1\ \text{kg})(4.37\times10^{5}\ \text{ms}^{-1})}$$

$$\lambda = 1.516\times10^{-38}\ \text{m}$$

Question 2.61:

If the position of the electron is measured within an accuracy of + 0.002 nm, calculate the uncertainty in the momentum of the electron. Suppose the momentum of the electron is $h/4\pi_m \times 0.05$ nm, is there any problem in defining this value.

Answer

From Heisenberg's uncertainty principle,

$$\Delta x \times \Delta p = \frac{h}{4\pi} \Rightarrow \Delta p = \frac{1}{\Delta x}\cdot\frac{h}{4\pi}$$

Where,

Δx = uncertainty in position of the electron

Δp = uncertainty in momentum of the electron

Substituting the values in the expression of Δp:

$$\Delta p = \frac{1}{0.002\,\text{nm}} \times \frac{6.626\times10^{-34}\ \text{Js}}{4\times(3.14)}$$

$$= \frac{1}{2\times10^{-12}\ \text{m}} \times \frac{6.626\times10^{-34}\ \text{Js}}{4\times3.14}$$

$= 2.637 \times 10^{-23}\ \text{Jsm}^{-1}$

$\Delta p = 2.637 \times 10^{-23}\ \text{kgms}^{-1}$ (1 J = 1 $\text{kgms}^2\text{s}^{-1}$)

$\therefore$ Uncertainty in the momentum of the electron = $2.637 \times 10^{-23}\ \text{kgms}^{-1}$.

Actual momentum $= \dfrac{h}{4\pi_m \times 0.05\ \text{nm}}$

$$= \frac{6.626\times10^{-34}\ \text{Js}}{4\times3.14\times5.0\times10^{-11}\ \text{m}}$$

$= 1.055 \times 10^{-24}\ \text{kgms}^{-1}$

Since the magnitude of the actual momentum is smaller than the uncertainty, the value cannot be defined.

Website: www.vidhyarjan.com Email: contact@vidhyarjan.com Mobile: 9999 249717

Head Office: 1/3-H-A-2, Street # 6, East Azad Nagar, Delhi-110051
(One Km from 'Welcome' Metro Station)

Question 2.62:

The quantum numbers of six electrons are given below. Arrange them in order of increasing energies. If any of these combination(s) has/have the same energy lists:

1. $n = 4, l = 2, m_l = -2, m_s = -1/2$
2. $n = 3, l = 2, m_l = 1, m_s = +1/2$
3. $n = 4, l = 1, m_l = 0, m_s = +1/2$
4. $n = 3, l = 2, m_l = -2, m_s = -1/2$
5. $n = 3, l = 1, m_l = -1, m_s = +1/2$
6. $n = 4, l = 1, m_l = 0, m_s = +1/2$

Answer

For $n = 4$ and $l = 2$, the orbital occupied is 4*d.*

For $n = 3$ and $l = 2$, the orbital occupied is 3*d.*

For $n = 4$ and $l = 1$, the orbital occupied is 4*p.*

Hence, the six electrons i.e., 1, 2, 3, 4, 5, and 6 are present in the 4*d*, 3*d*, 4*p*, 3*d*, 3*p,* and 4*p* orbitals respectively.

Therefore, the increasing order of energies is 5(3*p*) < 2(3*d*) = 4(3*d*) < 3(4*p*) = 6(4*p*) < 1 (4*d*).

Question 2.63:

The bromine atom possesses 35 electrons. It contains 6 electrons in 2*p* orbital, 6 electrons in 3*p* orbital and 5 electrons in 4*p* orbital. Which of these electron experiences the lowest effective nuclear charge?

Answer

Nuclear charge experienced by an electron (present in a multi-electron atom) is dependant upon the distance between the nucleus and the orbital, in which the electron is present. As the distance increases, the effective nuclear charge also decreases.

Among *p*-orbitals, 4*p* orbitals are farthest from the nucleus of bromine atom with (+35) charge. Hence, the electrons in the 4*p* orbital will experience the lowest effective nuclear charge. These electrons are shielded by electrons present in the 2*p* and 3*p* orbitals along with the *s*-orbitals. Therefore, they will experience the lowest nuclear charge.

Question 2.64:

Website: www.vidhyarjan.com *Email: contact@vidhyarjan.com* *Mobile: 9999 249717*

Head Office: 1/3-H-A-2, Street # 6, East Azad Nagar, Delhi-110051
(One Km from 'Welcome' Metro Station)

Among the following pairs of orbitals which orbital will experience the larger effective nuclear charge? (i) 2*s* and 3*s*, (ii) 4*d* and 4*f,* (iii) 3*d* and 3*p*

Answer

Nuclear charge is defined as the net positive charge experienced by an electron in the orbital of a multi-electron atom. The closer the orbital, the greater is the nuclear charge experienced by the electron (s) in it.

(i) The electron(s) present in the 2*s* orbital will experience greater nuclear charge (being closer to the nucleus) than the electron(s) in the 3*s* orbital.

(ii) 4*d* will experience greater nuclear charge than 4*f* since 4*d* is closer to the nucleus.

(iii) 3*p* will experience greater nuclear charge since it is closer to the nucleus than 3*f*.

Question 2.65:

The unpaired electrons in Al and Si are present in 3p orbital. Which electrons will experience more effective nuclear charge from the nucleus?

Answer

Nuclear charge is defined as the net positive charge experienced by an electron in a multi-electron atom.

The higher the atomic number, the higher is the nuclear charge. Silicon has 14 protons while aluminium has 13 protons. Hence, silicon has a larger nuclear charge of (+14) than aluminium, which has a nuclear charge of (+13). Thus, the electrons in the 3*p* orbital of silicon will experience a more effective nuclear charge than aluminium.

Question 2.66:

Indicate the number of unpaired electrons in: (a) P, (b) Si, (c) Cr, (d) Fe and (e) Kr.

Answer

(a)

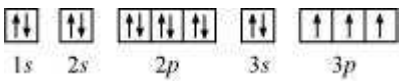

Phosphorus (P):

Atomic number = 15

The electronic configuration of P is:

$1s^2\ 2s^2\ 2p^6\ 3s^2\ 3p^3$

The orbital picture of P can be represented as:

From the orbital picture, phosphorus has **three** unpaired electrons.

Website: www.vidhyarjan.com *Email: contact@vidhyarjan.com* *Mobile: 9999 249717*

Head Office: 1/3-H-A-2, Street # 6, East Azad Nagar, Delhi-110051
(One Km from 'Welcome' Metro Station)

(b)

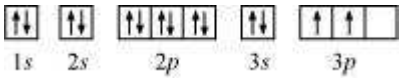

Silicon (Si):

Atomic number = 14

The electronic configuration of Si is:

$1s^2\ 2s^2\ 2p^6\ 3s^2\ 3p^2$

The orbital picture of Si can be represented as:

From the orbital picture, silicon has **two** unpaired electrons.

(c)

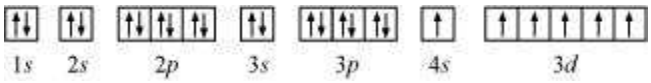

Chromium (Cr):

Atomic number = 24

The electronic configuration of Cr is:

$1s^2\ 2s^2\ 2p^6\ 3s^2\ 3p^6\ 4s^1\ 3d^5$

The orbital picture of chromium is:

From the orbital picture, chromium has **six** unpaired electrons.

(d)

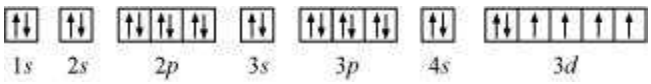

Iron (Fe):

Atomic number = 26

The electronic configuration is:

$1s^2\ 2s^2\ 2p^6\ 3s^2\ 3p^6\ 4s^2\ 3d^6$

The orbital picture of chromium is:

From the orbital picture, iron has **four** unpaired electrons.

(e)

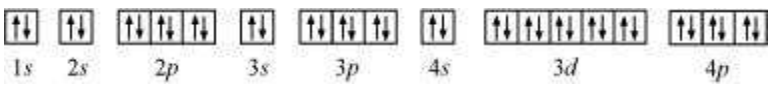

Krypton (Kr):

Atomic number = 36

The electronic configuration is:

$1s^2\ 2s^2\ 2p^6\ 3s^2\ 3p^6\ 4s^2\ 3d^{10}\ 4p^6$

The orbital picture of krypton is:

Since all orbitals are fully occupied, there are no unpaired electrons in krypton.

Question 2.67:

Website: www.vidhyarjan.com *Email: contact@vidhyarjan.com* *Mobile: 9999 249717*

Head Office: 1/3-H-A-2, Street # 6, East Azad Nagar, Delhi-110051
(One Km from 'Welcome' Metro Station)

(a) How many sub-shells are associated with n = 4? (b) How many electrons will be present in the sub-shells having m_s value of –1/2 for n = 4?

Answer

(a) n = 4 (Given)

For a given value of 'n', 'l' can have values from zero to (n – 1).

∴ l = 0, 1, 2, 3

Thus, four sub-shells are associated with n = 4, which are *s*, *p*, *d* and *f.*

(b) Number of orbitals in the nth shell = n^2

For n = 4

Number of orbitals = 16

If each orbital is taken fully, then it will have 1 electron with m_s value of $-\frac{1}{2}$.

∴ Number of electrons with m_s value of $\left(-\frac{1}{2}\right)$ is 16.

Website: www.vidhyarjan.com ***Email: contact@vidhyarjan.com*** ***Mobile: 9999 249717***

Head Office: 1/3-H-A-2, Street # 6, East Azad Nagar, Delhi-110051
(One Km from 'Welcome' Metro Station)